Angle colour!

Colour in the angles of each shape. Blue for right angles, red for an acute angle and green for and obtuse angle.

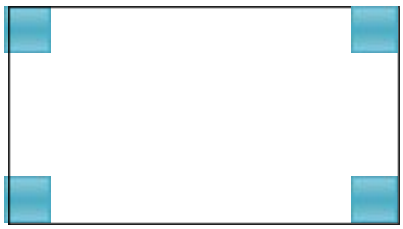

This one has been done for you.

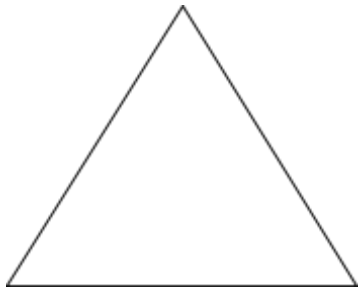

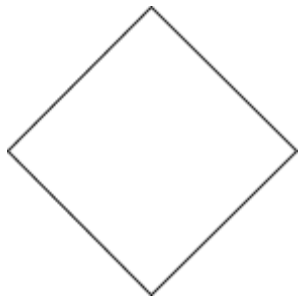

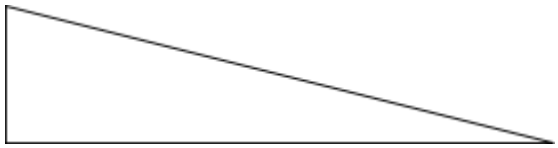

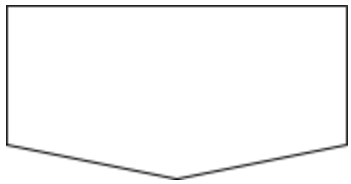

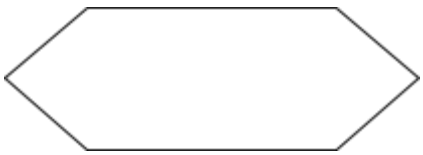

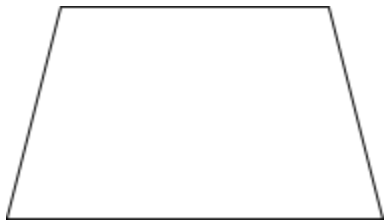

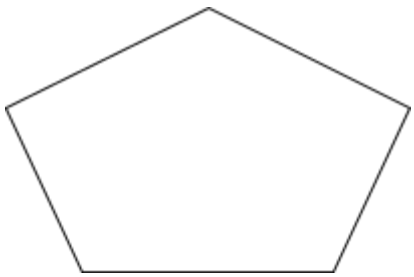

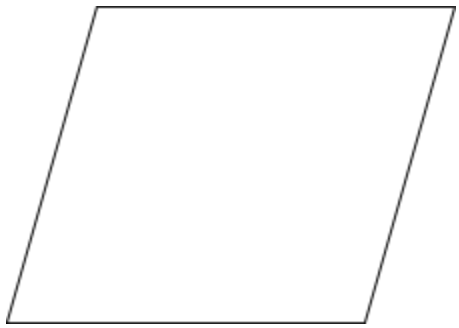

How many right angles are there? _____

How many obtuse angles are there? _____

How many acute angles are there? _____

How many angles are there altogether? _____